1x1: 3er Aufgaben (Lösung)

Rechne aus und markiere die Felder!

3 · 3 = 9

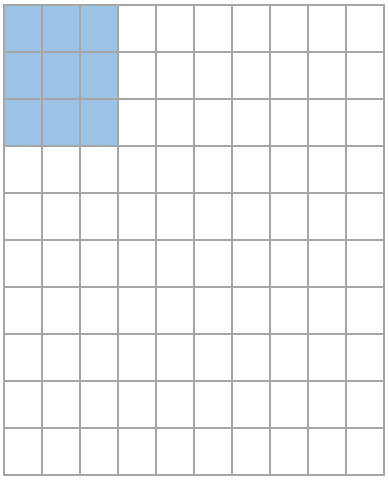

3 · 5 = 15

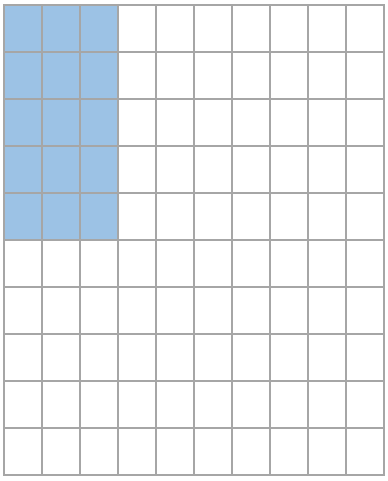

3 · 9 = 27

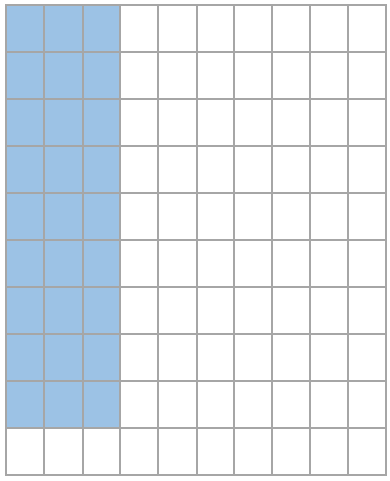

3 · 4 = 12

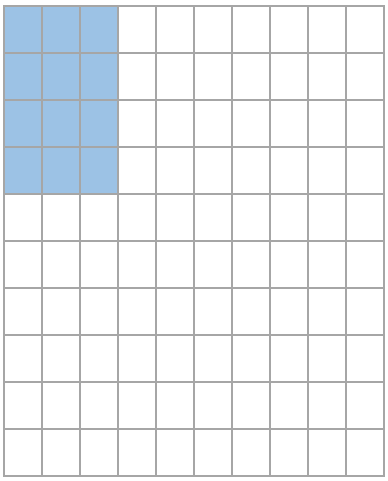

3 · 6 = 18

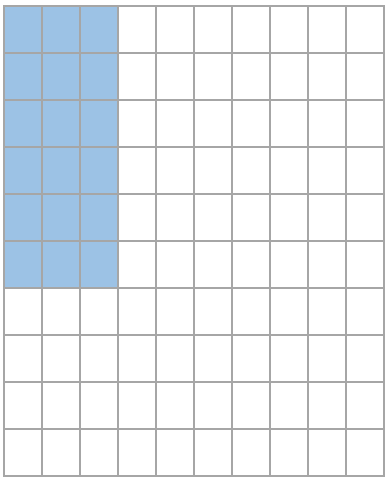

3 · 8 = 24

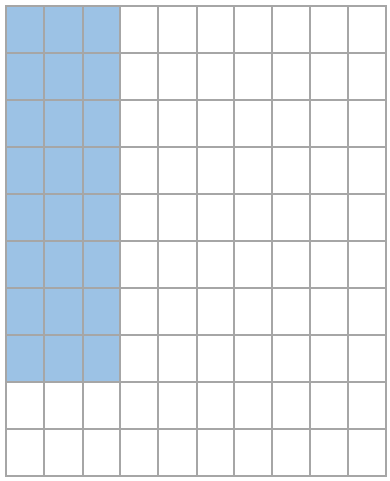

3 · 7 = 21

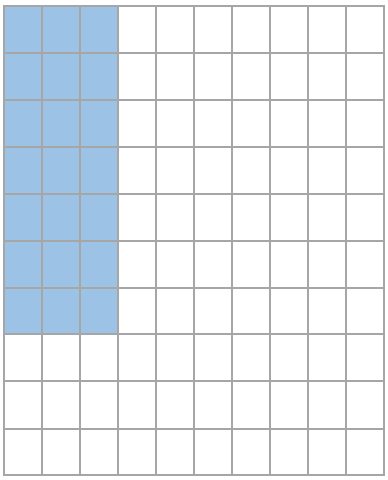

3 · 10 = 30

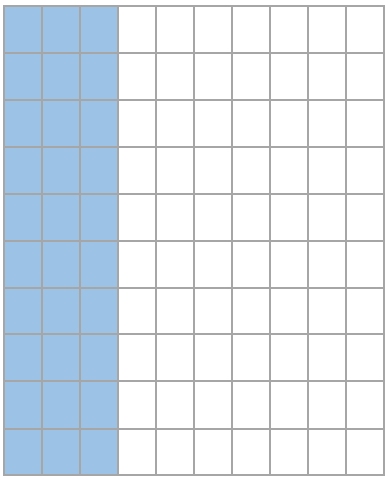

3 · 2 = 6

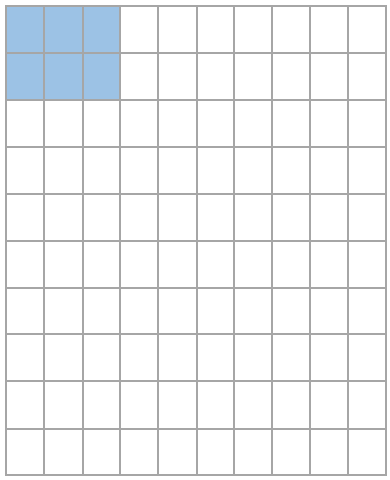

© www.grundschulkoenig.de