1x1: 7er Aufgaben (Lösung)

Rechne aus und markiere die Felder!

7 · 3 = 21

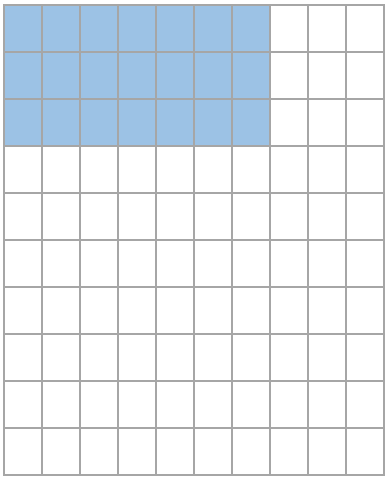

7 · 5 = 35

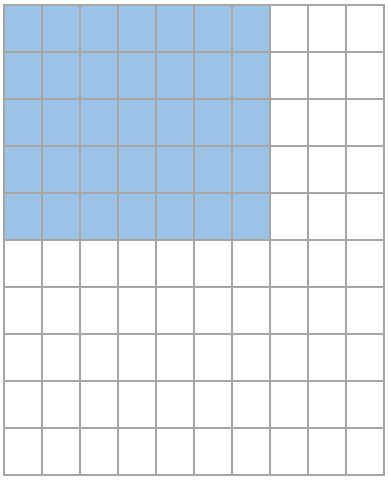

7 · 9 = 63

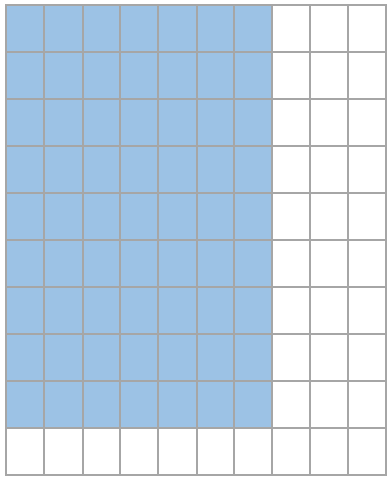

7 · 4 = 28

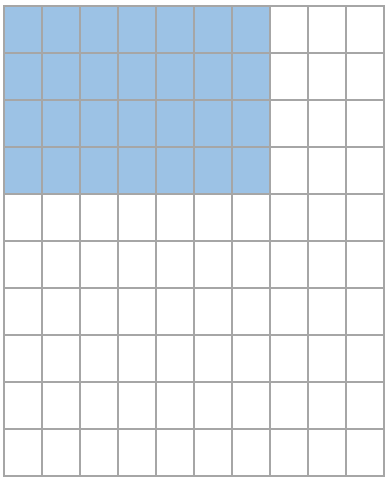

7 · 6 = 42

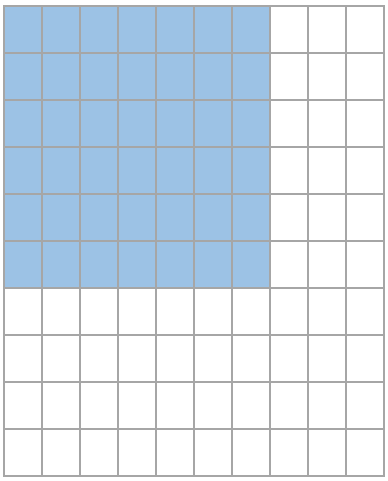

7 · 8 = 56

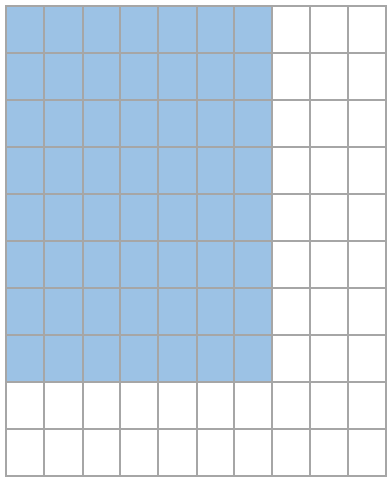

7 · 7 = 49

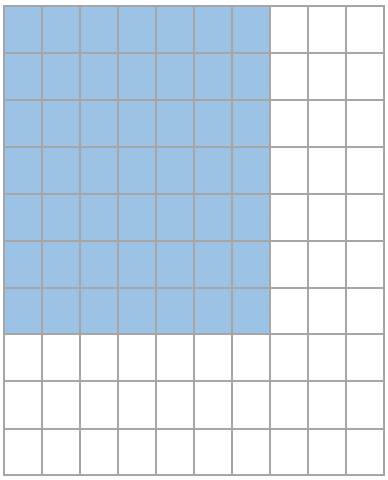

7 · 10 = 70

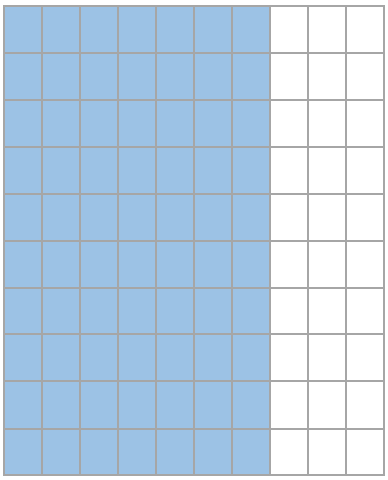

7 · 2 = 14

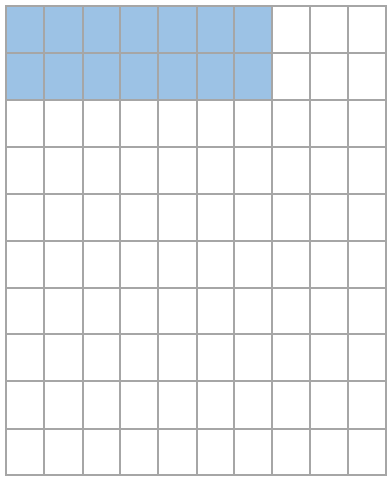

© www.grundschulkoenig.de