1x1: 9er Aufgaben (Lösung)

Rechne aus und markiere die Felder!

9 · 3 = 27

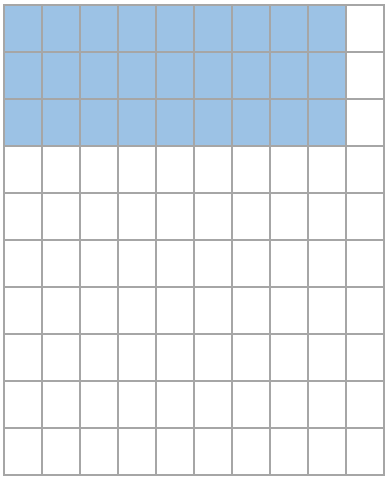

9 · 5 = 45

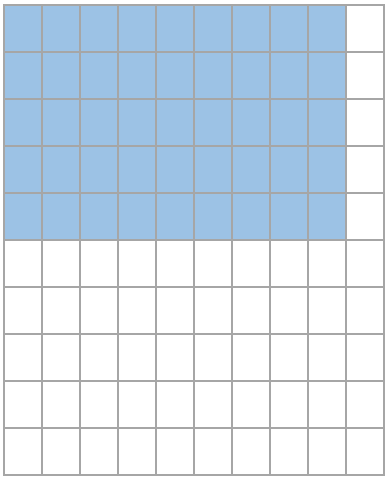

9 · 9 = 81

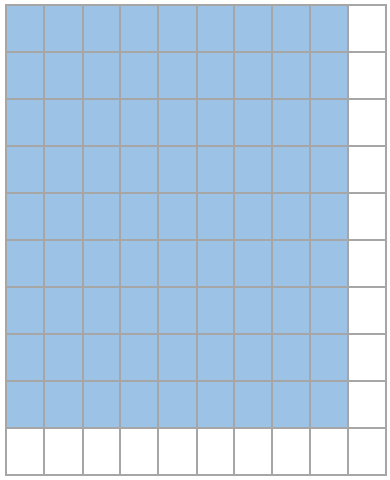

9 · 4 = 36

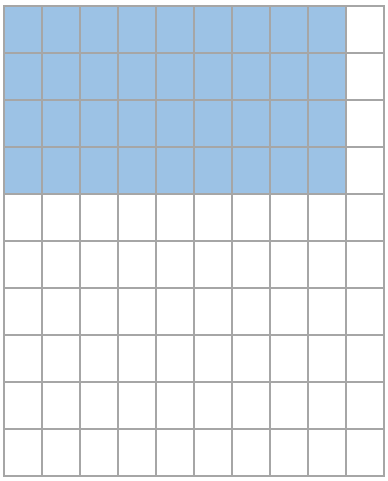

9 · 6 = 54

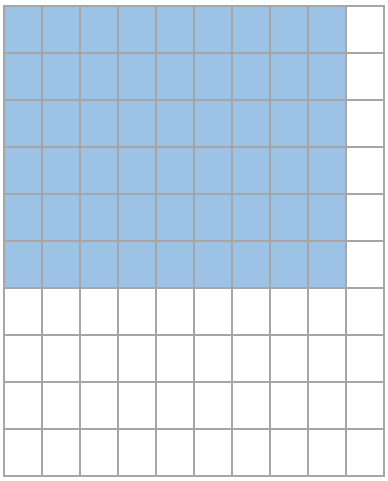

9 · 7 = 63

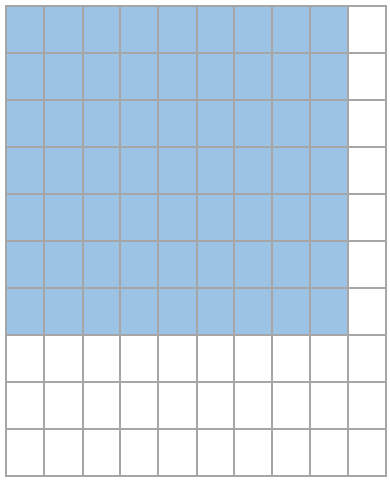

9 · 8 = 72

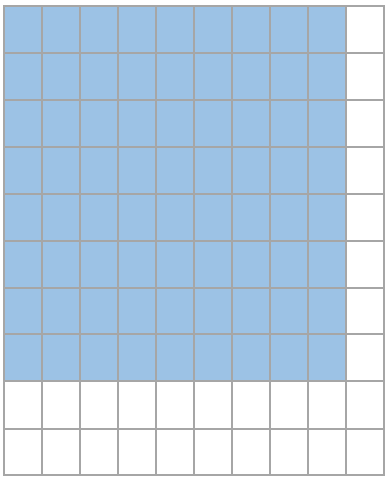

9 · 10 = 90

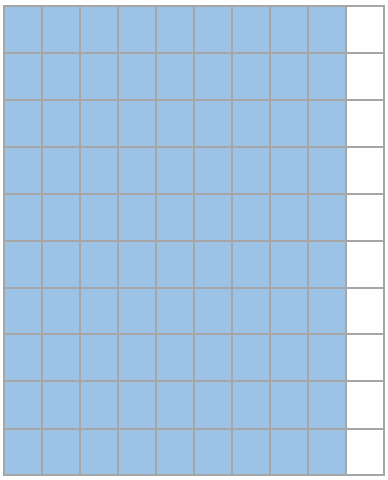

9 · 2 = 18

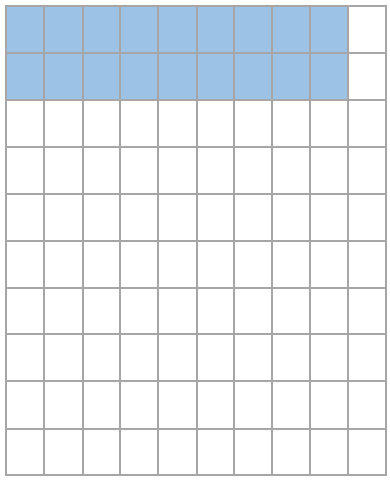

© www.grundschulkoenig.de