Brüche 3

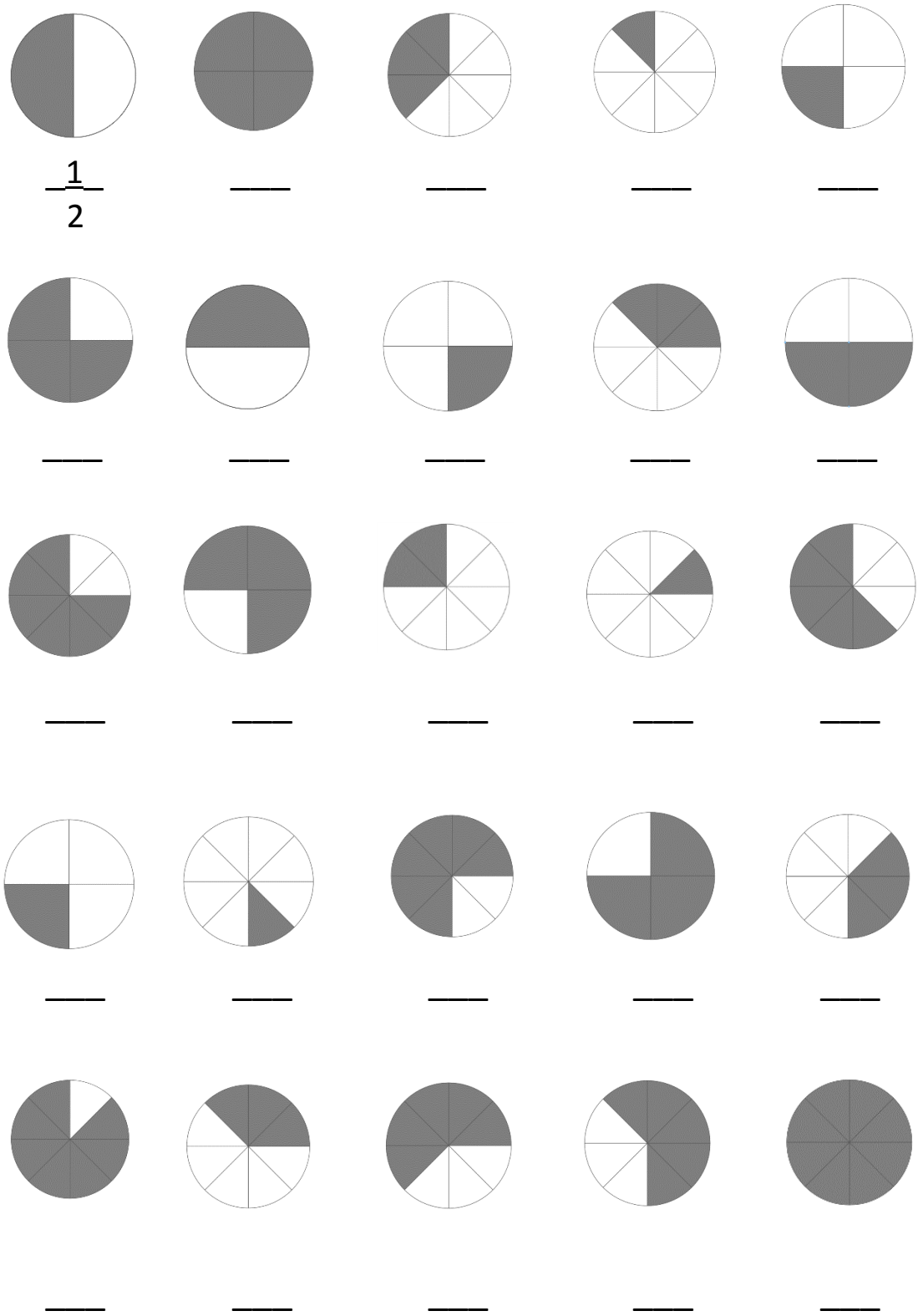

Schreibe unter jedes Bild den richtigen Bruch.

$\frac{1}{2}$

© www.grundschulkoenig.de